Department of
Education

GOVERNMENT OF
WESTERN AUSTRALIA

Shaping the future

Module 3 Resources

Resources to be printed and kept securely at all times.

60

78

102

540

960

1000

1364

1

2

3

4

5

6

7

8

9

10

12

14

Numeracy Module 3
Fractions card

A

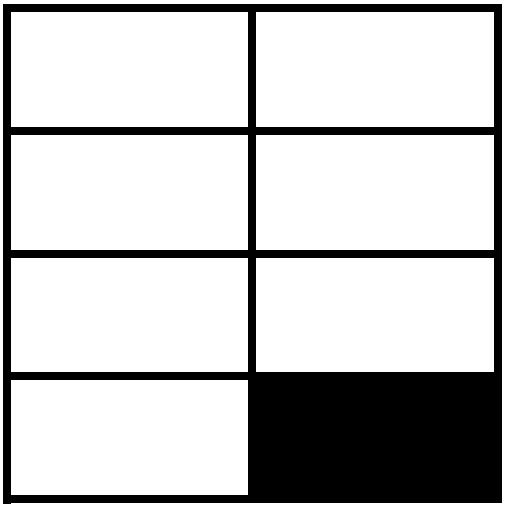

B

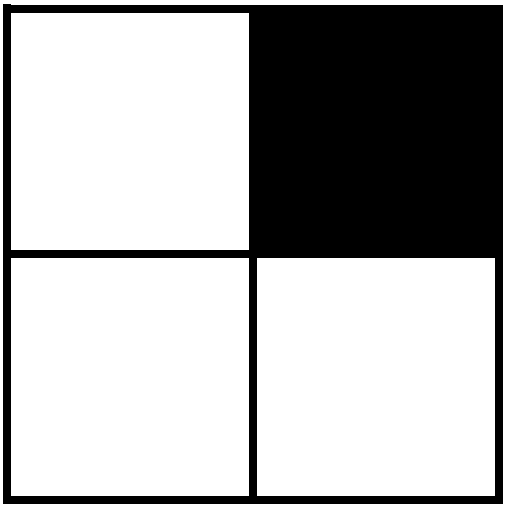

C

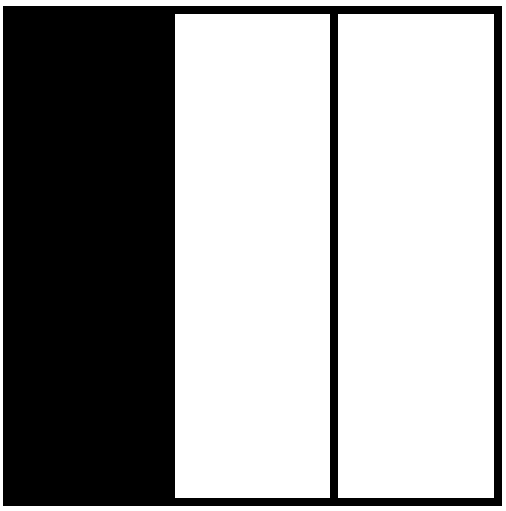

D

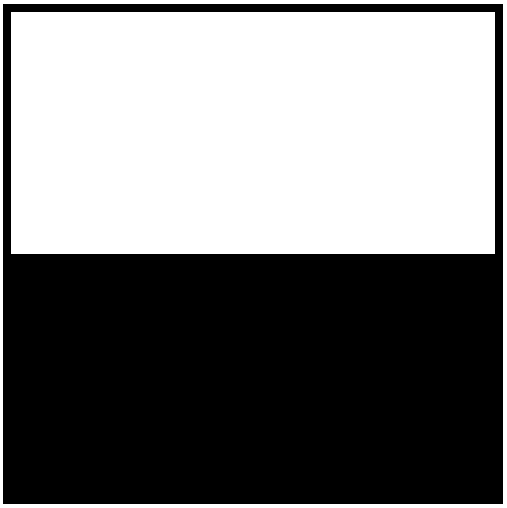

E

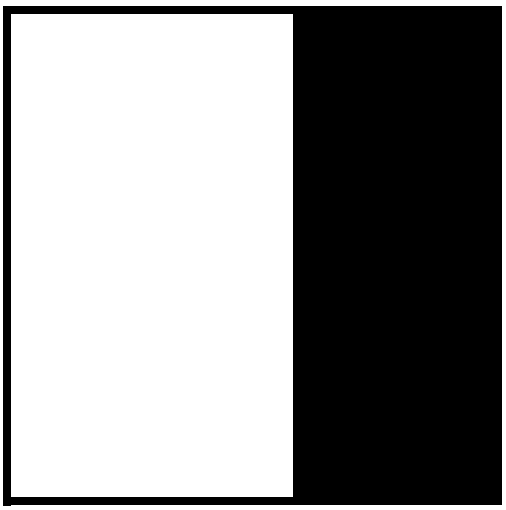

F

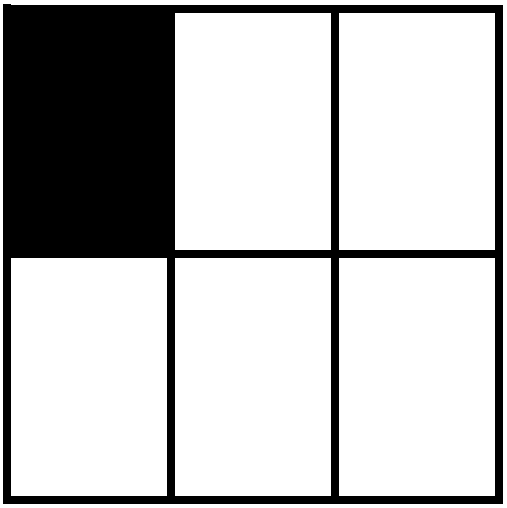

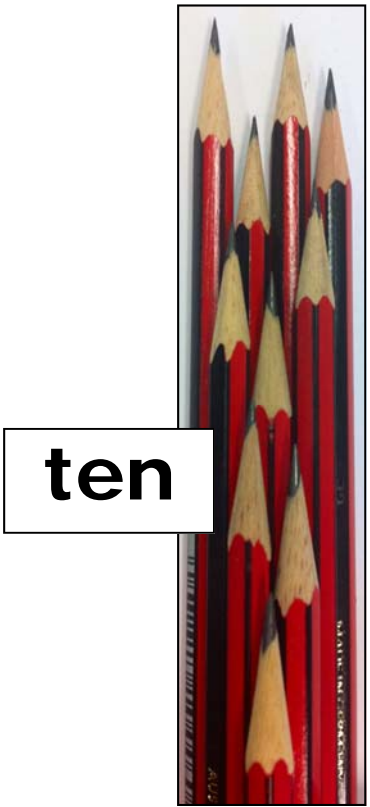

ten

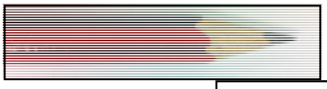

one

Numeracy Module 3 - Place Value Card 1

Which card shows the total of **43**?

Numeracy Module 3 - Place Value Card 2

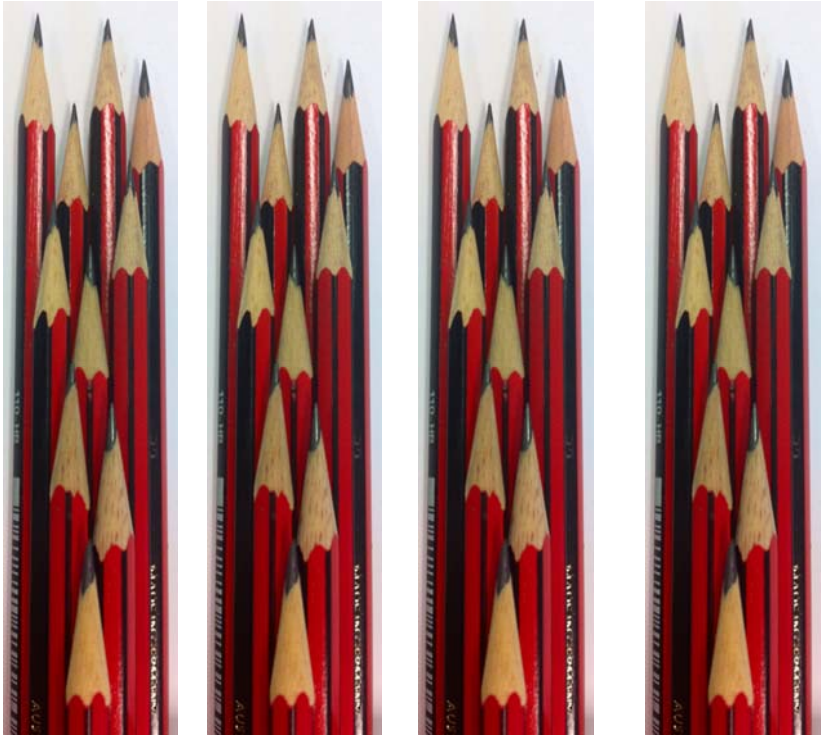

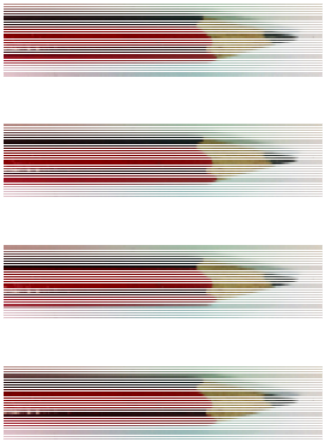

A

Numeracy Module 3 - Place Value Card 3

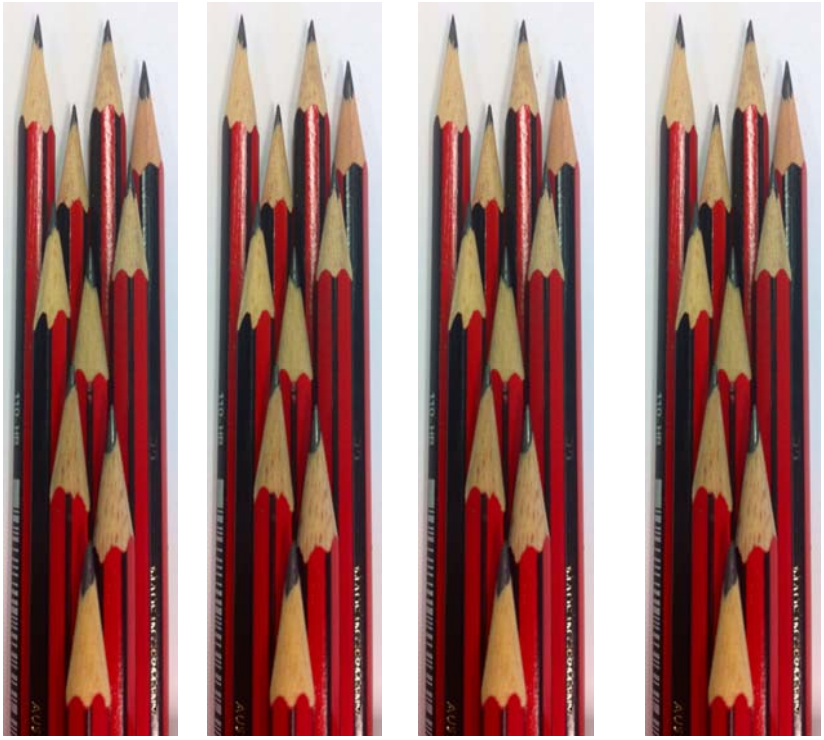

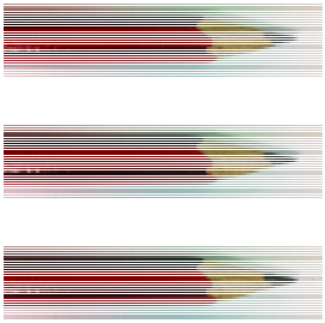

B

Numeracy Module 3 - Place Value Card 4

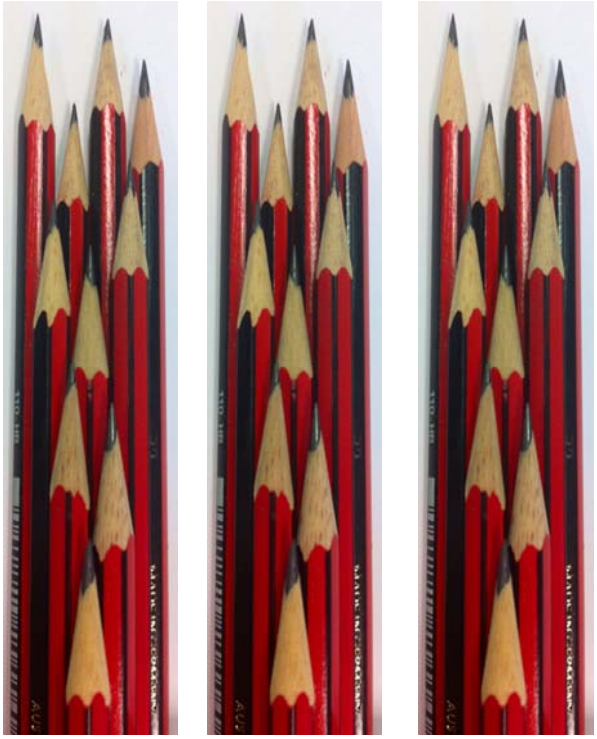

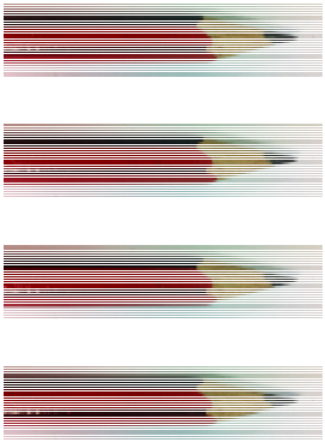

C

Numeracy Module 3 - Place Value Card 5

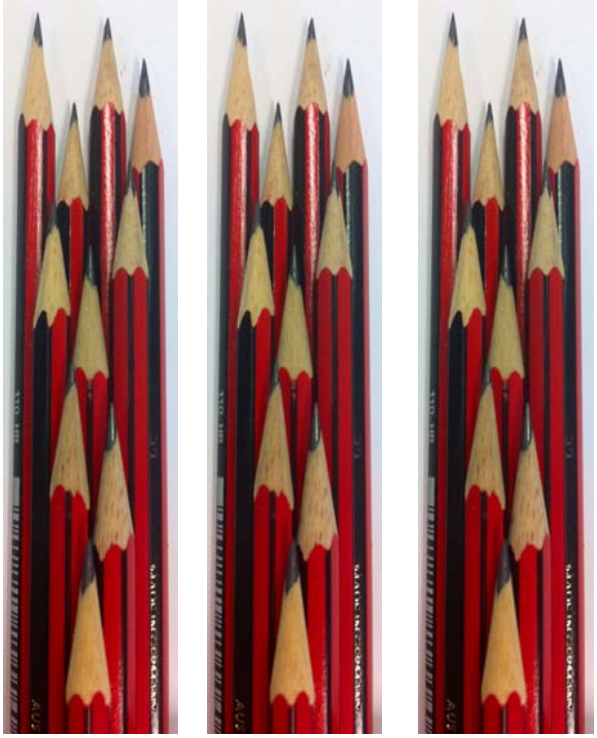

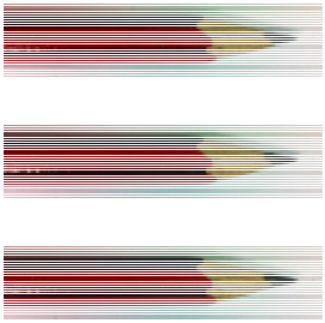

D

Numeracy Module 3 - Place Value Card 6

Task 1: ‘p’ words

pocket
pepper
pedal
punnet
practical
pentagon

© Department of Education Western Australia

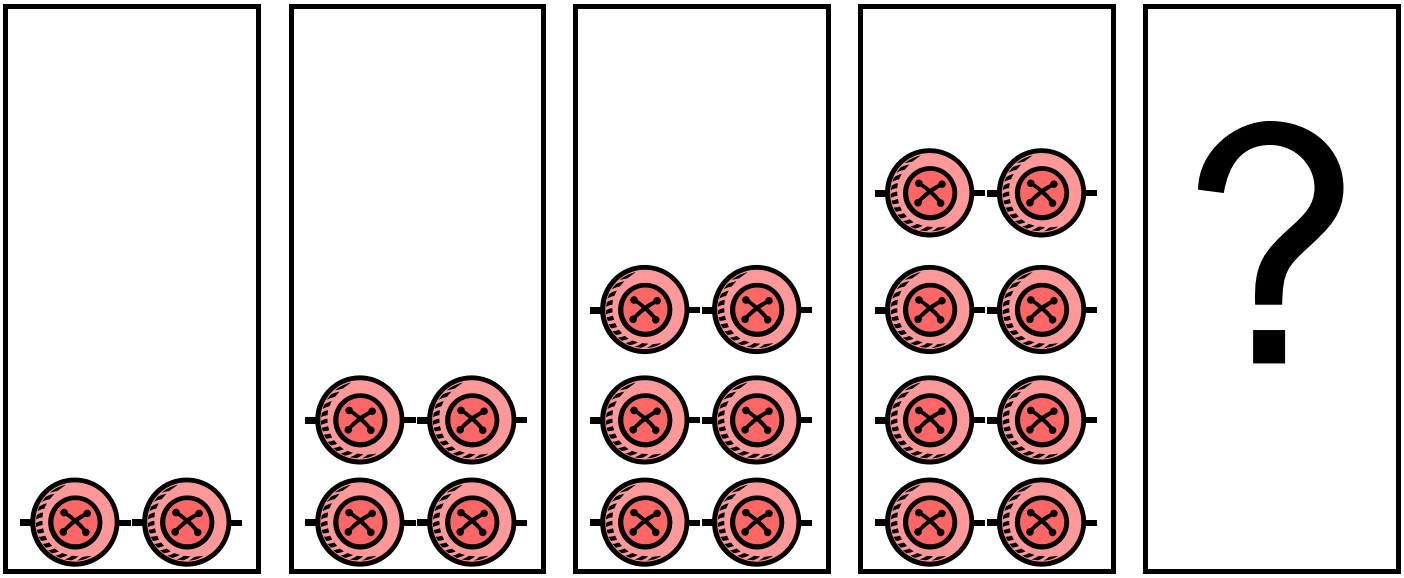

How many buttons will be in the next box?

10 12 14 16

Pentagonal Prism

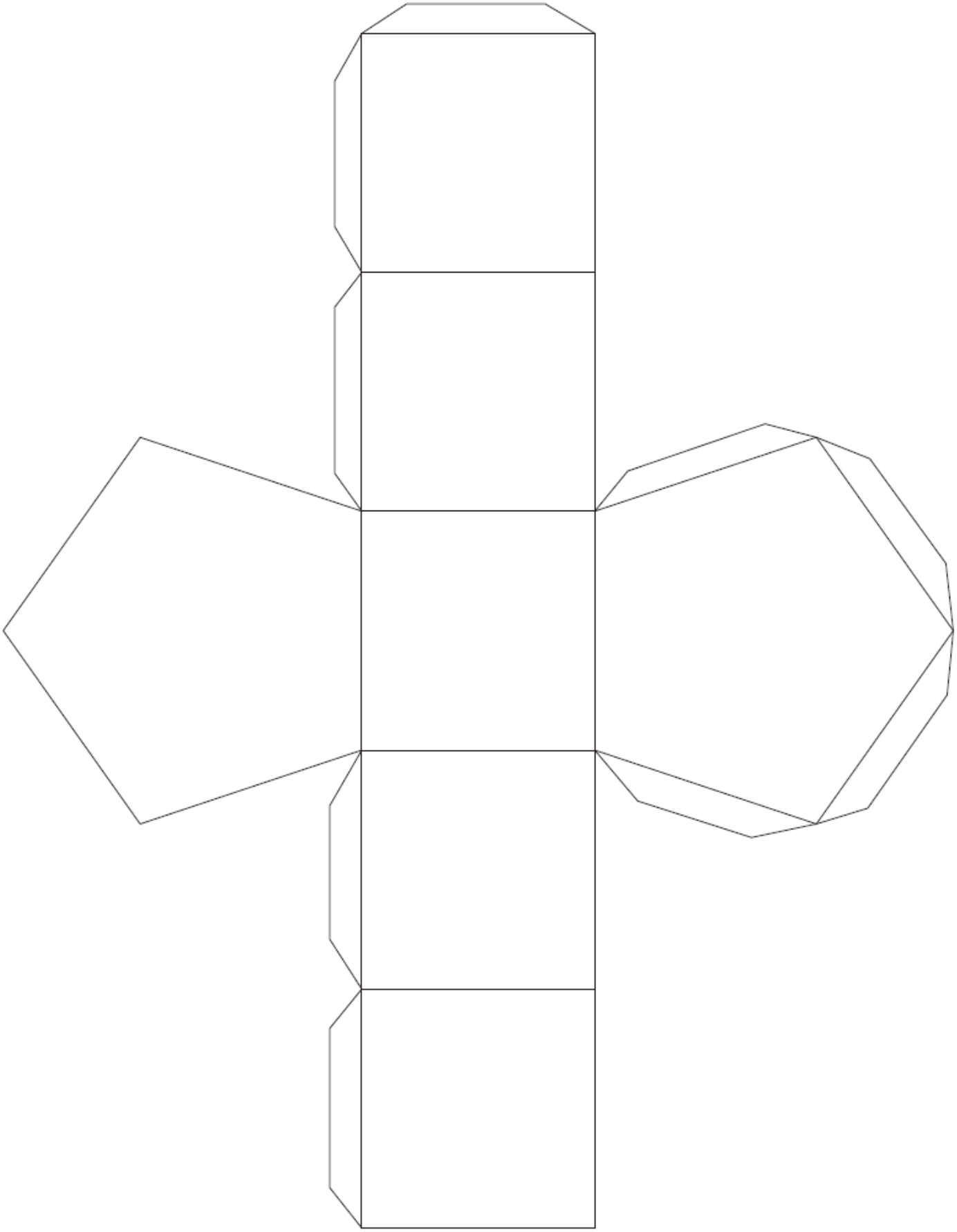

© Department of Education Western Australia

Blackie's Holiday Running record sheet

Date	Student's name

Page No.; *and* No. of words	Text	Errors	Self corrections	Additional comments
Sample Page 3 (11)	Uncle Jim was going camping……. "Have a good holiday, Uncle Jim!"	II	I	

Recording key	For each **correct word**	Do not record any mark against the word
	For each **error**	Mark the word with a line (**/**) and *record as an error*
	Self corrections	**When the self correction is correct:** Mark the word with a tick (✓) and *record as a self correction* (NOT an error)
		When the self correction is incorrect/an error: Mark the word with a cross (**x**) and *record as an error*

********** Start running record below **********

Record using a tally in both the 'Errors' & 'Self Corrections' columns			
Pg 5 (36)	You can have a holiday here with us, Blackie,"		
	said Kate. "Let's play in the garden.		
	I made this mouse for you." But Blackie did		
	not want to play with Kate. He wanted to go home.		
Pg 7 (28)	"Don't be sad, Blackie. You can sleep on my bed.		
	Don't tell Mum." But Blackie did not want to sleep		
	on Kate's bed. He wanted to go home.		
Pg 9 (31)	It wasn't easy to keep Blackie inside, because the		
	family did not have a pet of their own.		
	"Mum!" shouted Kate. "Don't let Blackie out!		
	He keeps trying to go home."		
Pg 11 (13)	Mum caught Blackie just in time, but she dropped		
	all the clean washing.		
Record the tally in each column (108 words)			

© Department of Education Western Australia

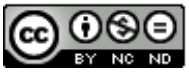

JULY

Sun	Mon	Tue	Wed	Thu	Fri	Sat
30	1	2	3	4	5	6
7	8	9	10	11	12	13
14	15	16	17	18	19	20
21	22	23	24	25	26	27
28	29	30	31	1	2	3

Numeracy Module 3 Task 4 Q5 –Number Pattern Card

Pattern 1 - Practice Pattern

15 20 25 ____ 35 40 45

Pattern 2

7 11 15 ____ 23 27 31

Pattern 3

35 32 29 ____ 23 20 17

Numeracy Module 3 – T2 Q4

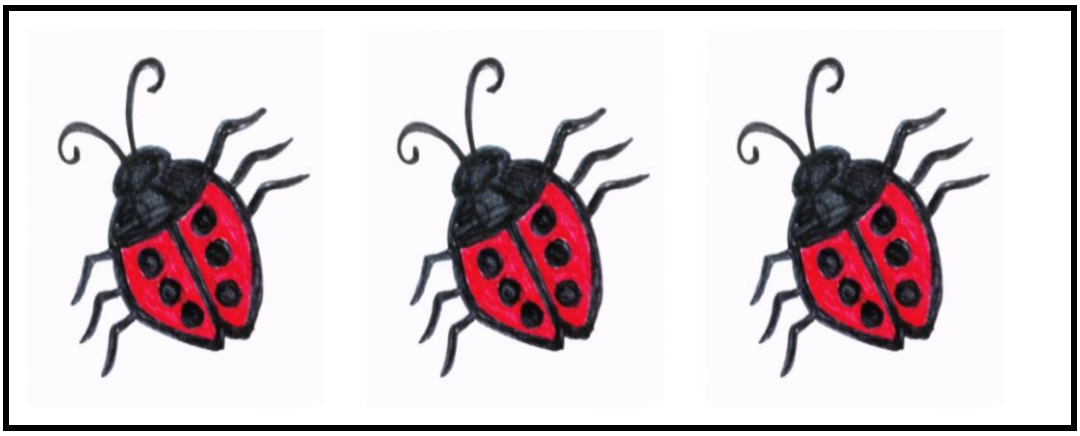

Which one of these ladybirds shows **one** way to work out the total number of spots?

3 + 3 + 3	6 + 3	6 - 3	6 + 6 + 6

Numeracy Module 3 – T2 Q5

Jim is 91 years old. Sam is 8 years old.

What is the difference in their ages?

11 years	83 years	97 years	99 years

I want you to use the blocks to measure the lines. Which line is longer?

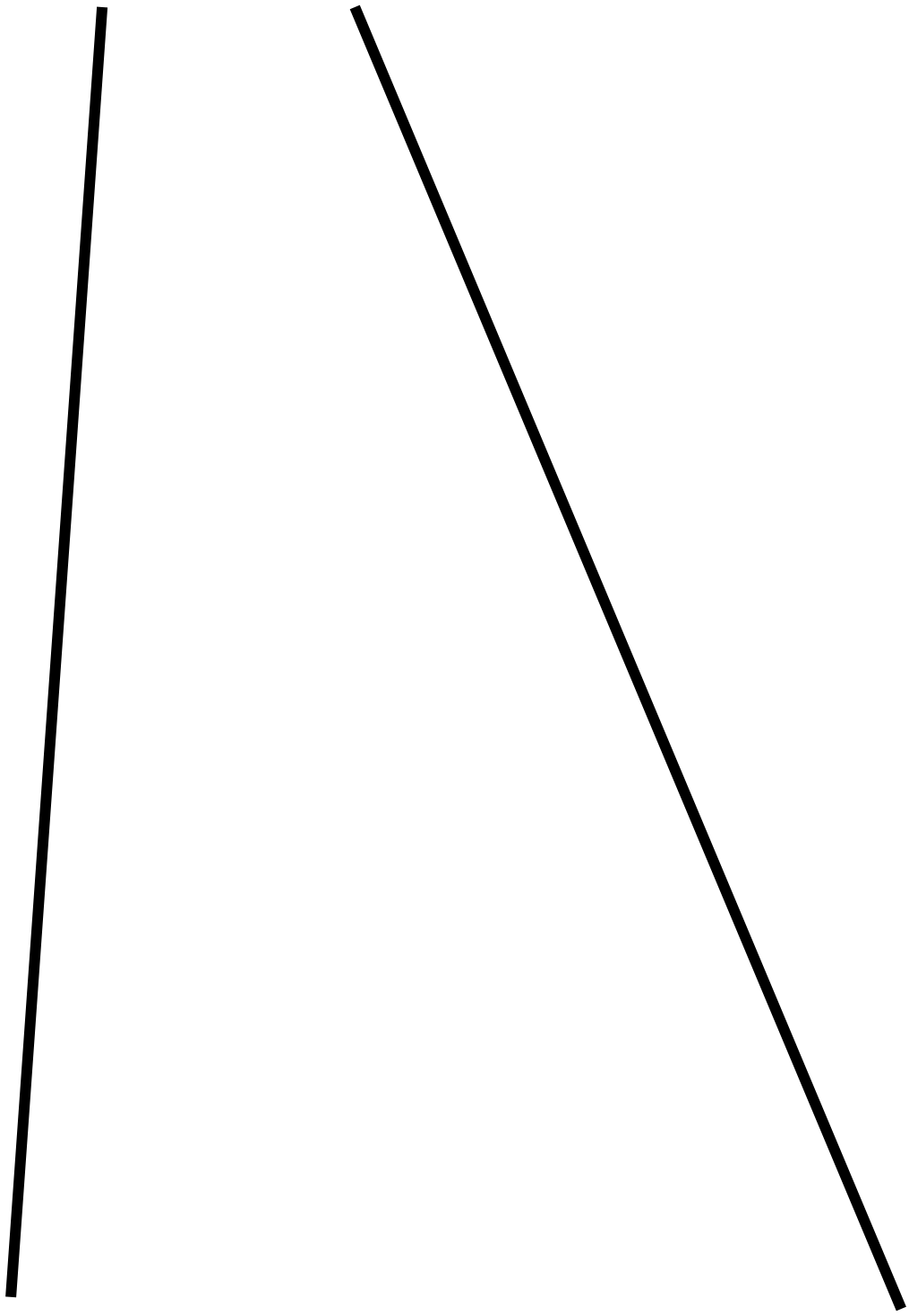

Tom rode his bike from his house to school.

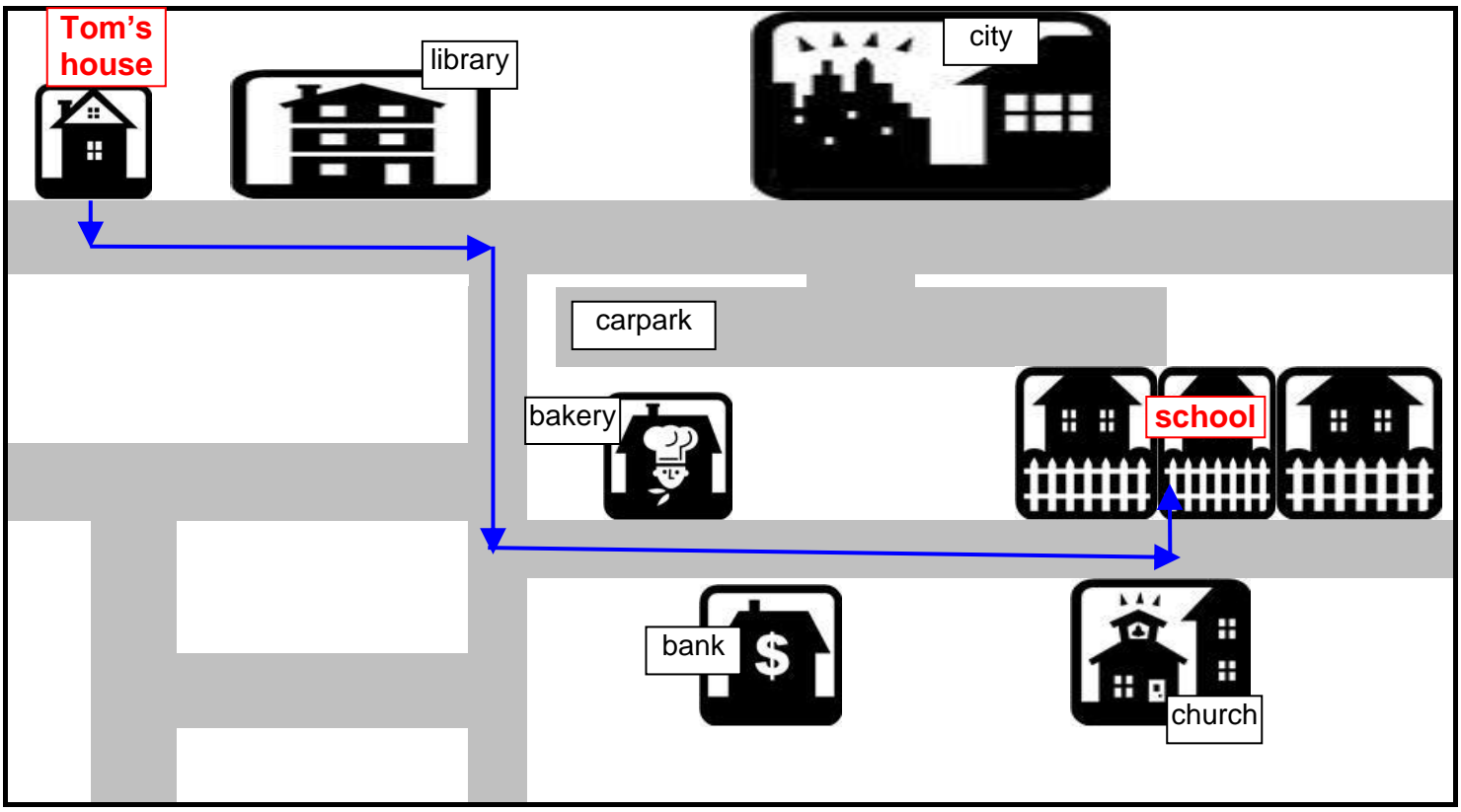

What was the **first** building he passed on his **right**?

library bakery bank church

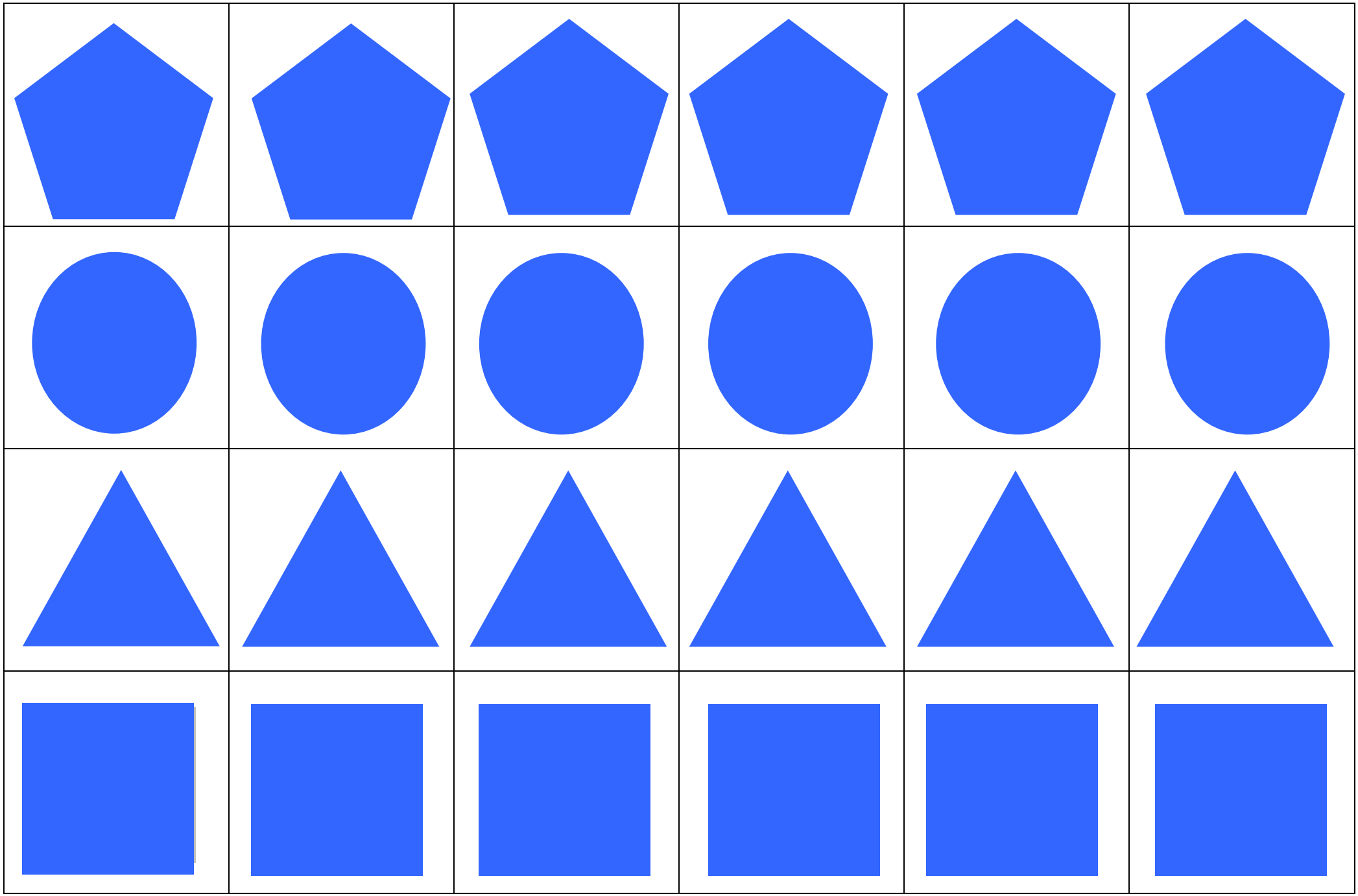